Lime in the Sand

Activity Sheet

Name: _____ Class: _____

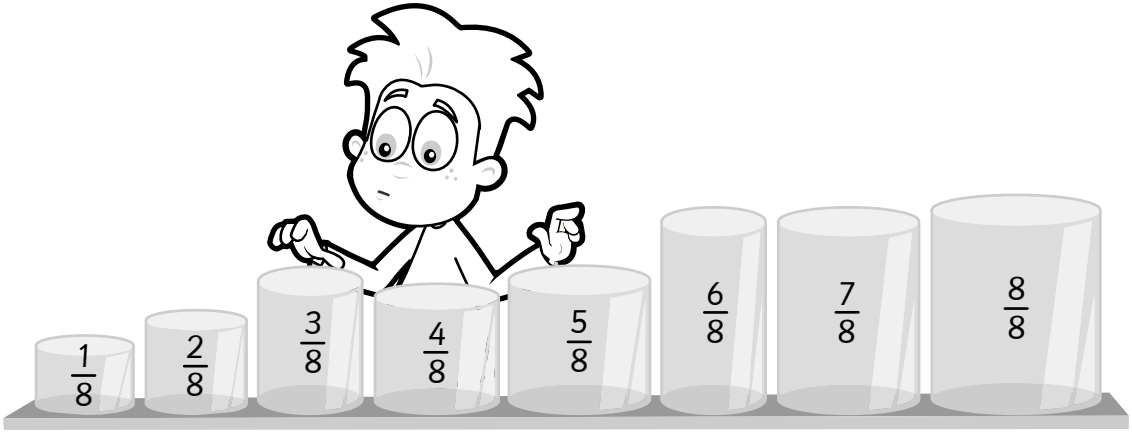

Show three different ways to divide each bag of sand into containers.
Draw a picture and write an equation to show your answers.

1

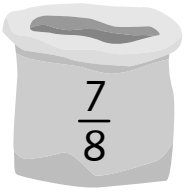

2

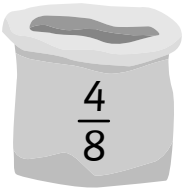

3

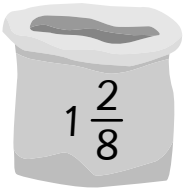

4

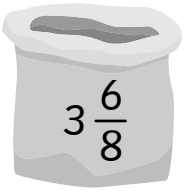

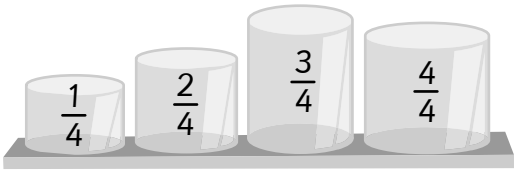

Show two different ways to divide each bag of sand into the fourth cup containers.
Draw a picture and write an equation to show your answers.

5

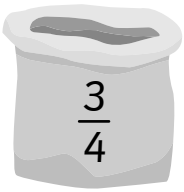

6

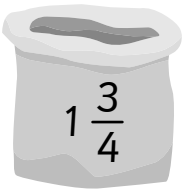

© Edmentum