One, Two, Bee

Activity Sheet

Name: _____ Class: _____

How many bees in all?
Write the number in the box.

1

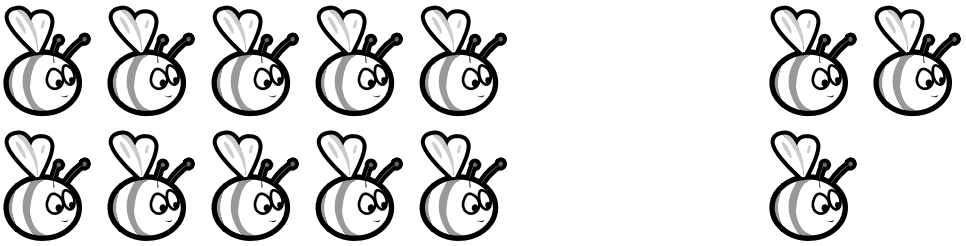

10 + 3 = ☐

2

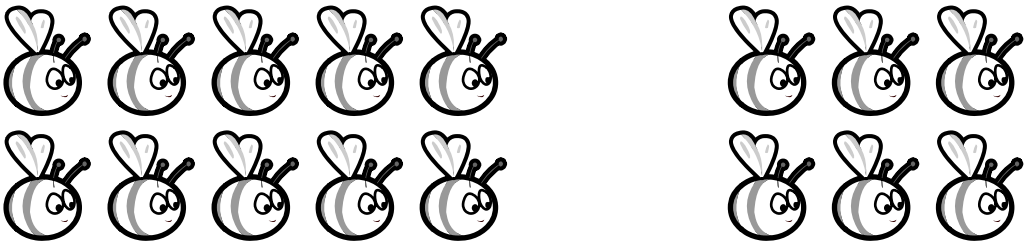

10 + 6 = ☐

3

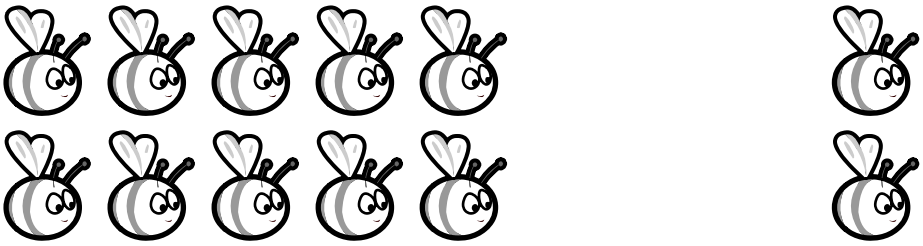

10 + 2 = ☐

4

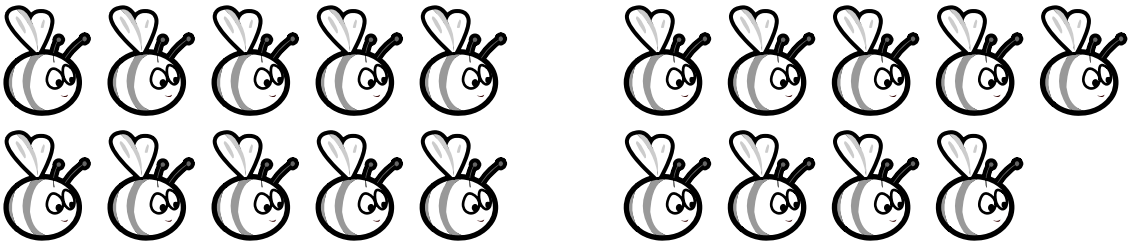

10 + 9 = ☐

5

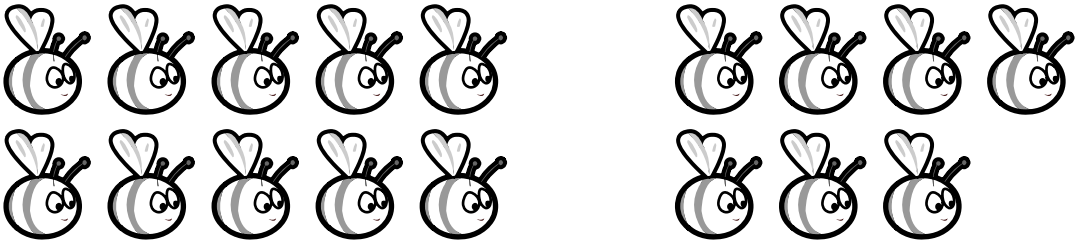

10 + 7 = ☐

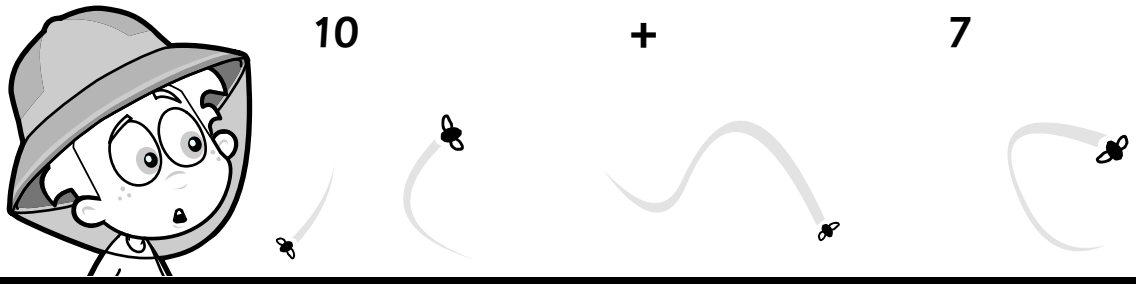

© Edmentum