Ready for Blast Off

Activity Sheet

Name: _____ Class: _____

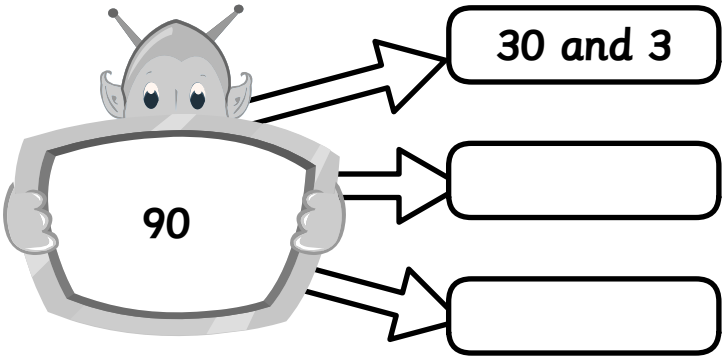

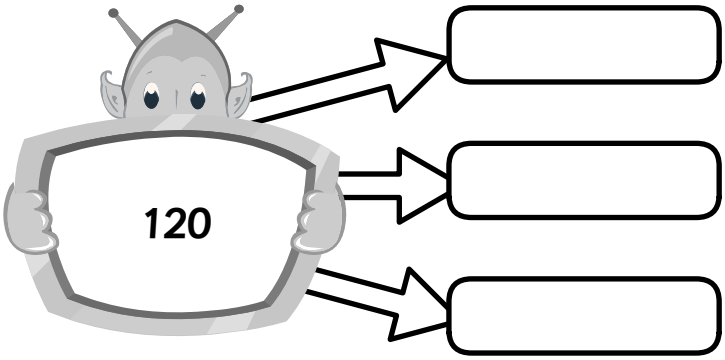

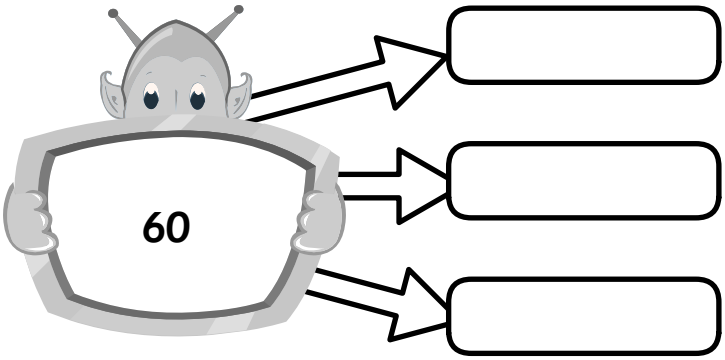

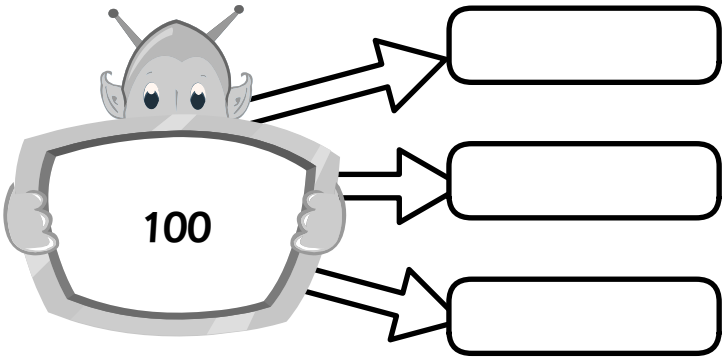

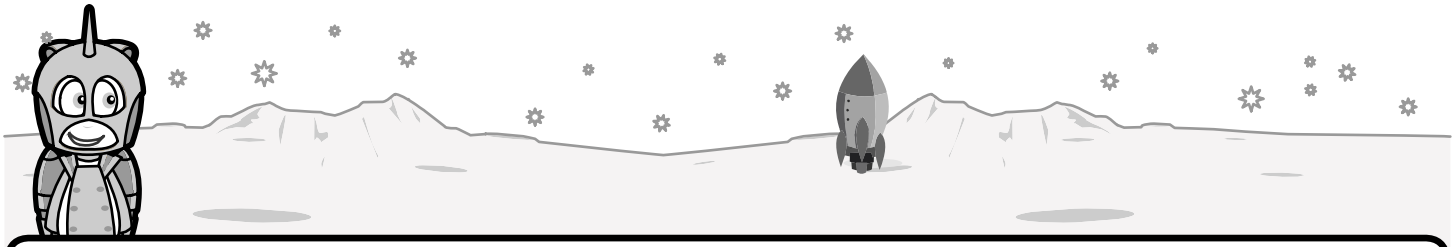

List three pairs of factors for the numbers below.
The first one has been done for you.

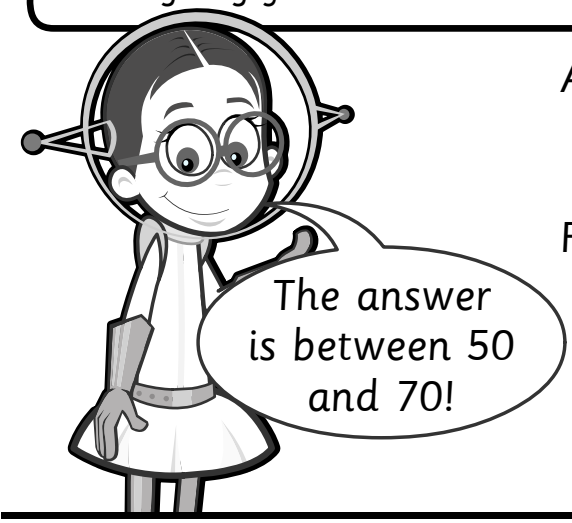

Meg found a number between 1 and 100 that has 12 factors.
She is giving you a clue. What is the number?

Answer: _____

Factors: _____

_____

© Edmentum