Tanks a Lot

Activity Sheet

Name: _____ Class: _____

Use the dot paper to draw your own rectangular prism.
Label the edge lengths.
Then answer the questions.

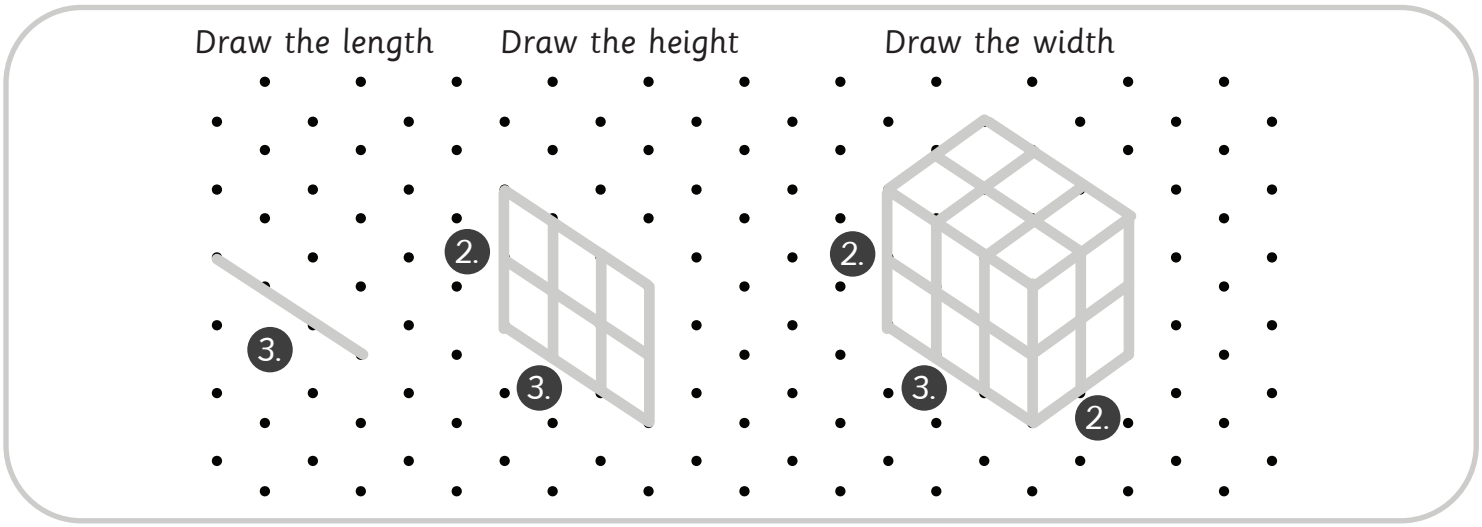

How to draw a rectangular prism:

© Edmentum

This may be reproduced for class use within current subscriber institutions.

Tanks a Lot

Activity Sheet

Name: _____ Class: _____

What are the edge lengths of your prism?

____ , ____ , ____ units

What is the area of the base of your rectangular prism?

____ square units

What is the volume of your prism?

____ cubic units

Explain two ways you can find the volume.

© Edmentum

This may be reproduced for class use within current subscriber institutions.