# Ten Pin
**Activity Sheet**

Name: _____ Class: _____

Count how many pins are knocked down.
Count how many pins are still standing.
Write the numbers in the boxes.

**1**

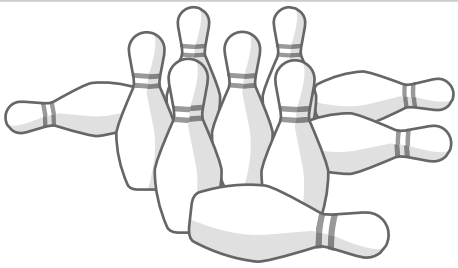

knocked down + standing = total

4 + 6 = 10

**2**

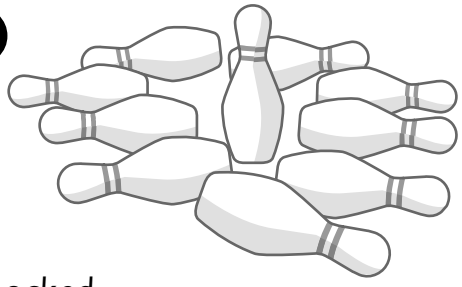

knocked down + standing = total

_____ + _____ = 10

**3**

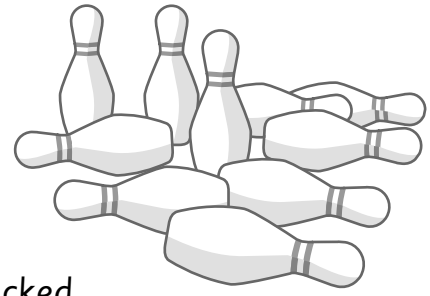

knocked down + standing = total

_____ + _____ = 10

**4**

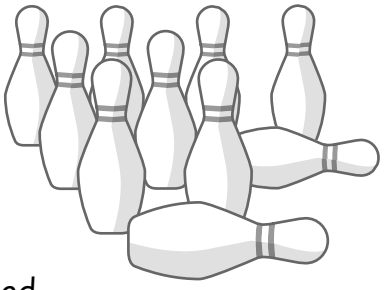

knocked down + standing = total

_____ + _____ = 10

**5**

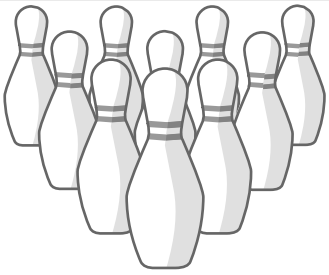

knocked down + standing = total

_____ + _____ = 10

**6**

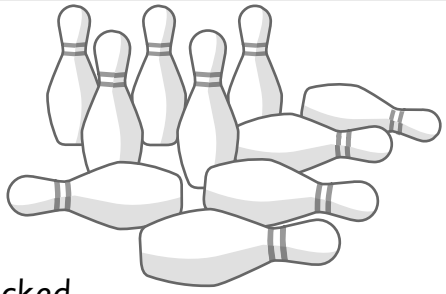

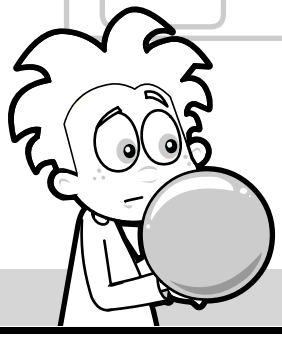

knocked down + standing = total

_____ + _____ = 10

© Edmentum